Name _____ Date _____

Picture Graphs - Guided Lesson

Complete the following problems:

1)

Name	Cows
Allen	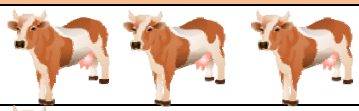
Kelly	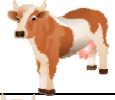
Parker	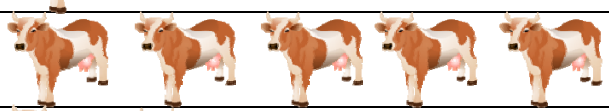
Smith	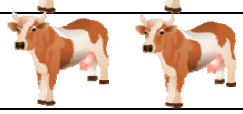

Each 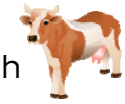 = 3 cows

Look at the pictograph and answer the following questions.

If one cow gives 3 liters milk every day, find the total liters of milk given by all cows that the four farmers own? _____

2)

Name	Toy Car
Peter	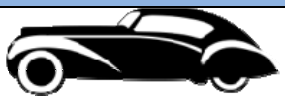
John	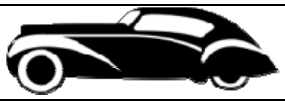
Allen	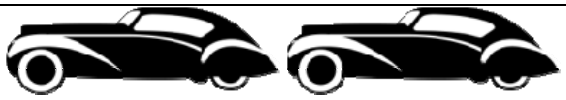
Bobby	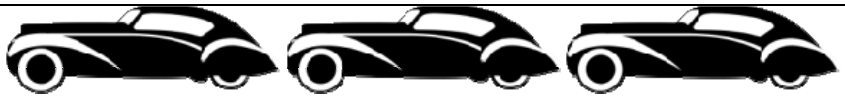

Tons of Free Math Worksheets at: © www.mathworksheetsland.com

Name _____ Date _____

Each 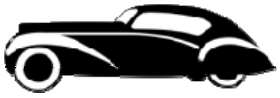 = 5 cars

Look at the pictograph and answer the following questions.

Who has the most cars? _____

How many cars does that person have? _____

3)

Name	Doll
Dolly	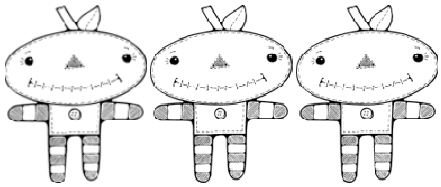
Shelly	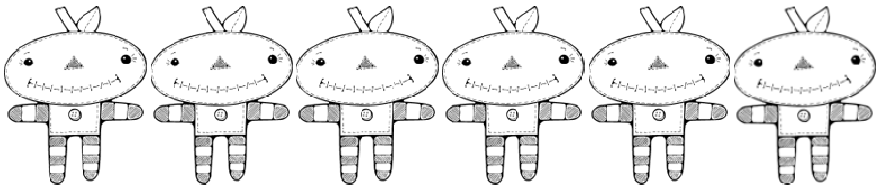
Rose	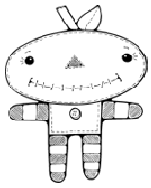
Marry	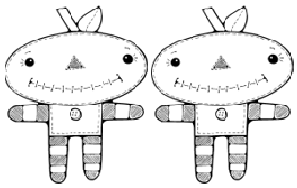

Each 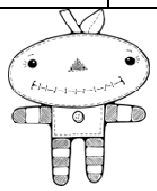 = 2 Barbie Doll

Look at the pictograph and answer the following questions.

If cost of 1 doll is $ 7, how much is the cost of all the dolls?

Tons of Free Math Worksheets at: © www.mathworksheetsland.com