Name _____ Date _____

Division as Sharing - Guided Lesson

Complete the following problems.

1.

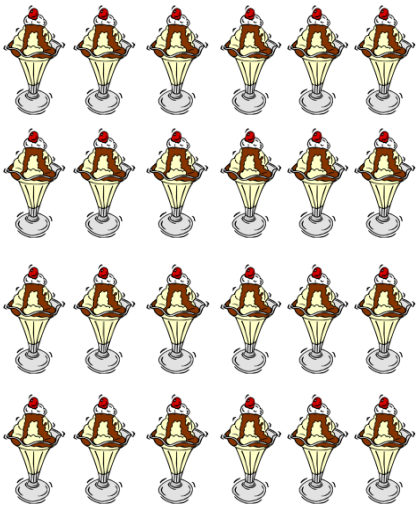

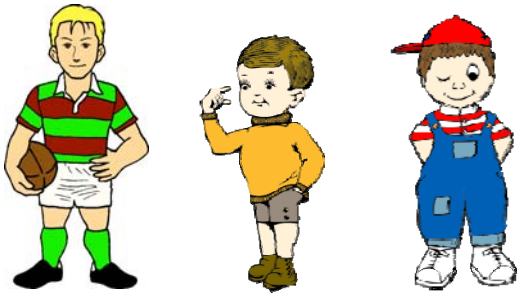

You have to share the ice creams so that each boy has five more than the last one. How many ice creams will each boy have?

2.

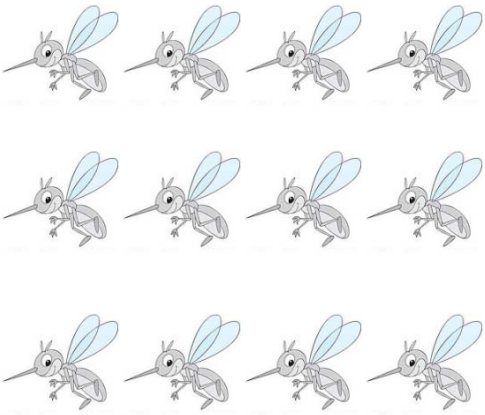

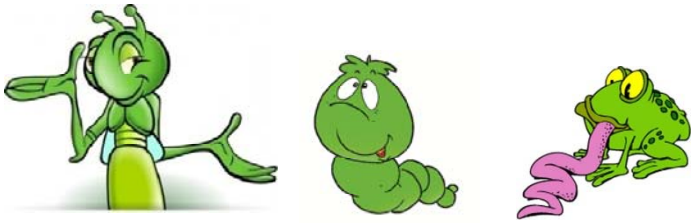

Share the mosquitoes so that each animal has three more than the last one.

Tons of Free Math Worksheets at: © www.mathworksheetsland.com

Name _____ Date _____

3.

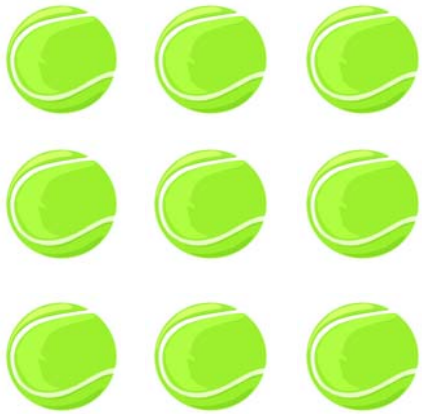

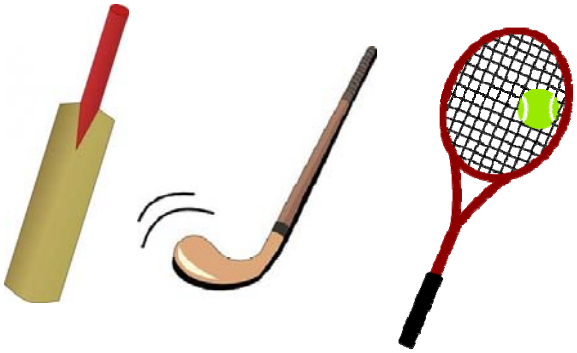

Share the balls so that each bat has two more balls than the last one.

Tons of Free Math Worksheets at: © www.mathworksheetsland.com