High School Algebra Core Curriculum Math Test

Math Common Core Sampler Test

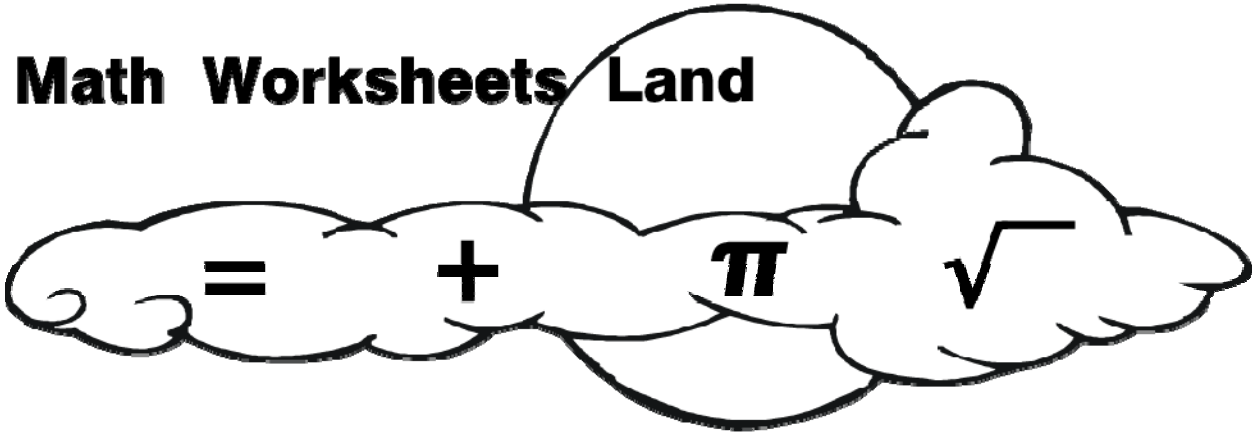

Our High School Algebra sampler covers the twenty most common questions that we see targeted for this level. For complete tests and break downs of each section, please check out web site listed below.

High School Algebra Common Core Math Tests:

http://www.mathworksheetsland.com/tests/hsalgebra.html

For Full Algebra Worksheets, Quizzes, and Homework Samples:

http://www.mathworksheetsland.com/algebra/

Name _____ Date _____

QUIZ 1 OUTLINE

1. Rewriting Expressions -HSA-SSE.A.2
2. Solving Quadratic Equations
3. Completing the Square in a Quadratic Expression
4. Writing Expression for Geometric Sequences
5. Polynomial Addition and Subtraction
6. Polynomial Multiplication
7. Rewriting Rational Expressions
8. Adding and Subtracting Rational Expressions
9. Creating Equations with Two or More Variables
10. Quadratic Equations: Completing the Square
11. Solving Quadratic Equations By Factoring
12. Solving Systems of Equations
13. Solving Rational and Radical Equations
14. Finding and Using the Discriminant
15. Linear Equations as a Matrix Equation
16. Using Graphs of Equations
17. Identifying Zeroes of Binomials
18. Proving Polynomial Identities
19. Multiplying and Dividing Rational Expressions
20. Rearranging and Understanding Formulas

© www.mathworksheetsland.com

Name _____ Date _____

Complete all of the problems.

Instructions: Rewrite the expression in the format presented.

1. **5j – (j – 2k) +36 +5k** **Rewrite as: _____ + _____ +36**

Instructions: Solve the Quadratic Equation

2. $r^2 + 3r = 0$

Instructions: Find the missing value to make the polynomials a perfect-square quadratic.

3. $f^2 - 10f +$ _____

Instructions: Write an equation to describe the sequence below. Use n to represent the position of a term in the sequence, where n = 1 for the first term.

4. **7, 28, 112, ...**

Write your answer using decimals and integers.

$a_n = \square \; (\square)^{n-1}$

© www.mathworksheetsland.com

Name _____ Date _____

Instructions: Subtract

5. $(4x^2 + 3x - 8) - (7x^2 - x + 8)$

Instructions: Find the product and simplify.

6. $(a^3 - 3a + 6)(a^2 + a)$

Instructions: Simplify the rational expressions by rewriting them.

7. $\frac{d^2 + 2d + 1}{d^2 - 1}$

Instructions: Compute and simplify.

8. $\frac{4y^2}{5} + \frac{3y}{2} =$ _____

© www.mathworksheetsland.com

Name _____ Date _____

Instructions: Find the equation that gives the rule for this table.

9.

x	f(x)
4	24
7	45
9	59

Instructions: Find the missing value to make the polynomial a perfect-square quadratic.

10. $G^2 - 42G +$ _____

Instructions: Solve the quadratic equation.

11. $x^2 - 3x - 18 = 0$

Instructions: Solve using elimination.

12. $-6x + 2y = 7$
$6x + 6y = 1$

Instructions: Complete the problem by solving for the variable that is undefined.

13. $\sqrt{v} = \frac{2}{3}$

© www.mathworksheetsland.com

Name _____ Date _____

Instructions: Find the value of the discriminant.

14. $5z^2 - 2z + 1 = 0$

Instructions: Solve using augmented matrices.

15. $m - p = 2$
$p = 1$

16. **Graph the following equation.**

$f(x) = 2x + 2$

Instructions: Find the value of t for the following problem.

17. $(t + 14)(t - 5) = 0$

Instructions: Evaluate.

18. $(6b-7)(2b+3) =$ _____

© www.mathworksheetsland.com

Name _____ Date _____

Instructions: Divide. Write your answer in simplest form.

19. $\frac{h+1}{10+x} \div h + 1$

Instructions: Rearrange the equation to get k by itself.

20. $\frac{j+3}{2k} = 14$

© www.mathworksheetsland.com

Name _____ Date _____

Answer Key

1. **5j – (j – 2k) +36 +5k** **Rewrite as: 4j+ 7k +36**

Instructions: Solve the Quadratic Equation

2. $r^2 + 3r = 0$, **r=0, r=-3**

Instructions: Find the missing value to make the polynomials a perfect-square quadratic.

3. $f^2 - 10f +$ **25**

Instructions: Write an equation to describe the sequence below. Use n to represent the position of a term in the sequence, where n = 1 for the first term.

4. **7, 28, 112, ...**

Write your answer using decimals and integers.

a_n = $\square$ ($\square$)$^{n-1}$, **7(4)$^{n-1}$**

Instructions: Subtract

5. **$(4x^2 + 3x - 8) - (7x^2 - x + 8) = -3x^2+4x-16$**

Instructions: Find the product and simplify.

6. **$(a^3 - 3a + 6)(a^2 + a) = a^5+a^4-3a^3+3a^2+6a$**

© www.mathworksheetsland.com

Name _____ Date _____

Instructions: Simplify the rational expressions by rewriting them.

7. $\frac{d^2+2d+1}{d^2-1} = \frac{d+1}{d-1}$

Instructions: Compute and simplify.

8. $\frac{4y^2}{5} + \frac{3y}{2} = \frac{8y^2+15y}{10}$

Instructions: Find the equation that gives the rule for this table.

9. **f(x)=7x-4**

x	f(x)
4	24
7	45
9	59

Instructions: Find the missing value to make the polynomial a perfect-square quadratic.

10. $G^2 - 42G + 441$

Instructions: Solve the quadratic equation.

11. $x^2 - 3x - 18 = 0$, $x=6$, $x=-3$

© www.mathworksheetsland.com

Name _____ Date _____

Instructions: Solve using elimination.

12. **$-6x + 2y = 7$ $y=1, x= -5/6$**
$6x + 6y = 1$

Instructions: Complete the problem by solving for the variable that is undefined.

13. $\sqrt{v} = \frac{2}{3}$ **, v= 4/9**

Instructions: Find the value of the discriminant.

14. **$5z^2 - 2 + 1 = 0$, the discriminant is 4**

Instructions: Solve using augmented matrices.

15. **$m - p = 2$ $m=3$**
$p = 1$ $p=1$

16. **Graph the following equation.**

$f(x) = 2x + 2$

© www.mathworksheetsland.com

Name _____ Date _____

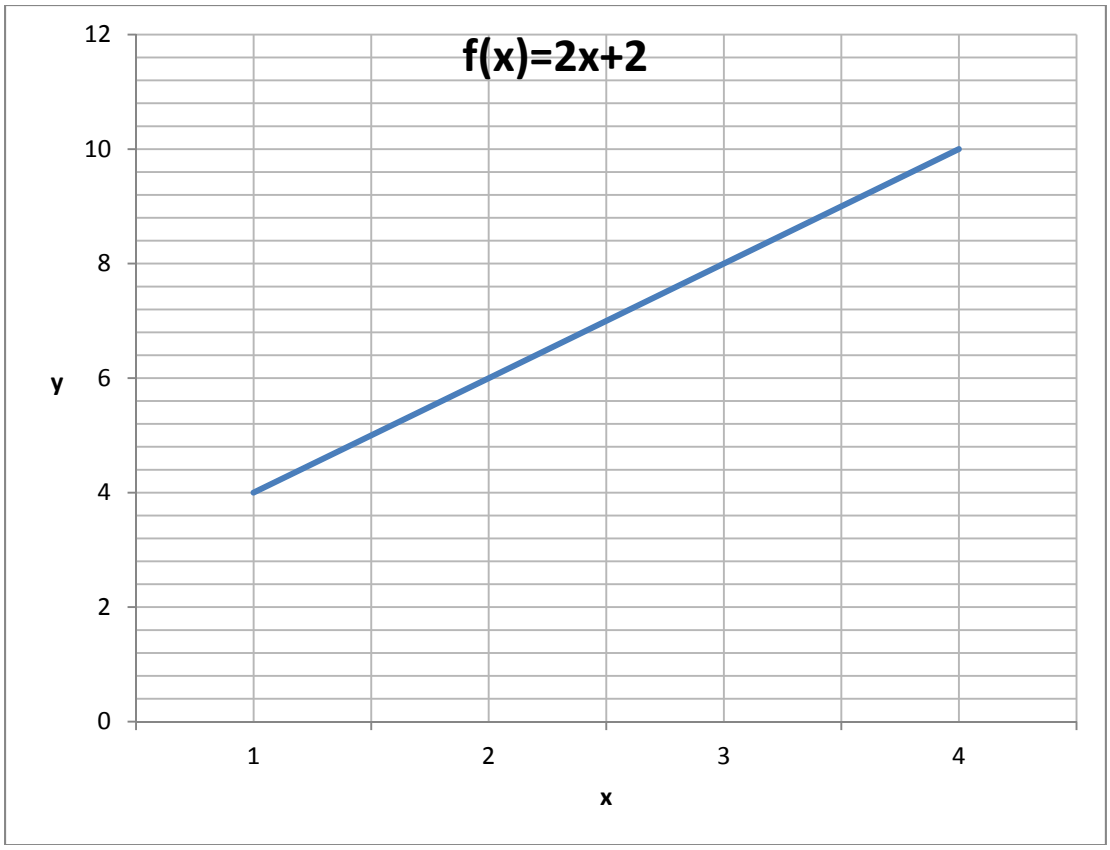

Instructions: Find the value of t for the following problem.

17. **(t + 14) (t -5) = 0, t=-14, t=5**

Instructions: Evaluate.

18. **(6b-7) (2b+3) = $12b^2$+4b-21**

Instructions: Divide. Write your answer in simplest form.

19. $\frac{h+1}{10+x}$ **÷ h + 1=** $\frac{1}{10+x}$

Instructions: Rearrange the equation to get k by itself.

20. $\frac{j+3}{2k}$ **= 14, k=** $\frac{j+3}{28}$

 © www.mathworksheetsland.com