Name _____ Date _____

Counting 1 to 5 Objects - Guided Lesson Explanation

Explanation#1

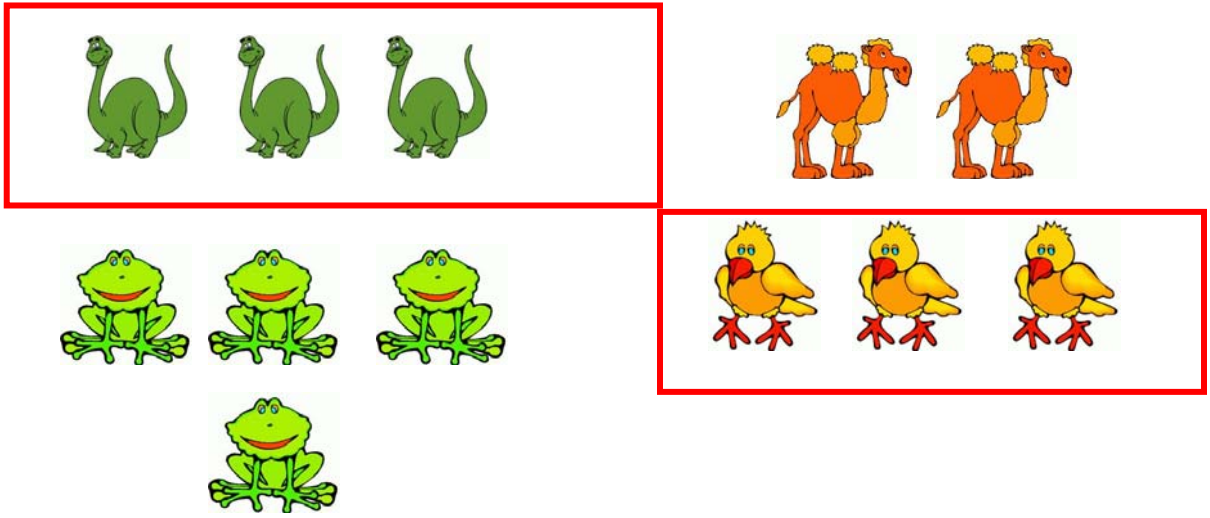

Both Group 1 and Group 4 have exactly 3 objects. Draw a box around both of them.

Explanation#2

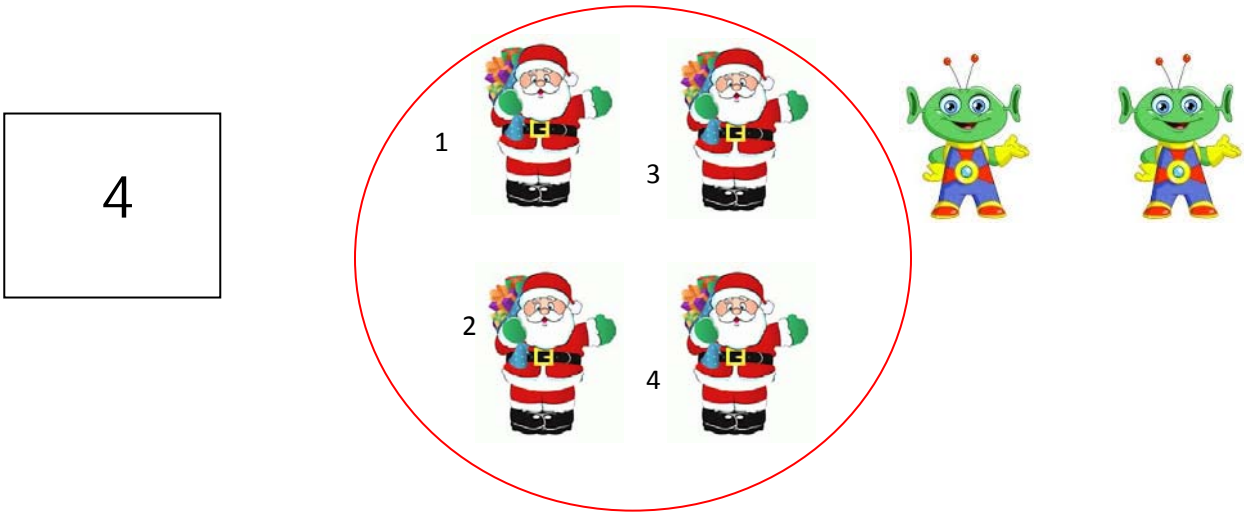

Count the objects in all the groups. Find the group with the same number of objects as the number in the box.

Tons of Free Math Worksheets at: © www.mathworksheetsland.com

Name _____ Date _____

3

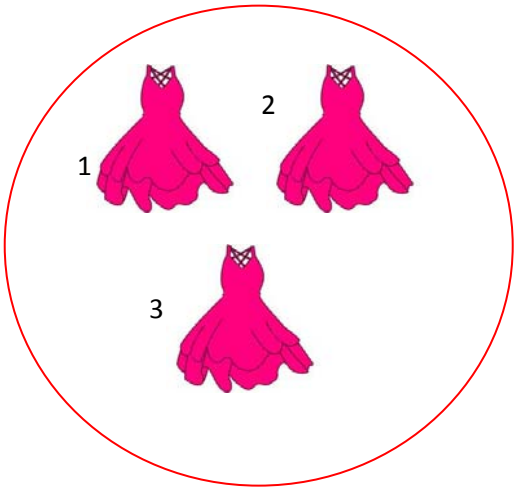

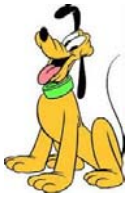

2

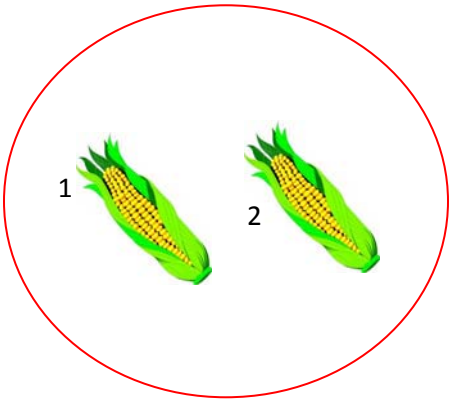

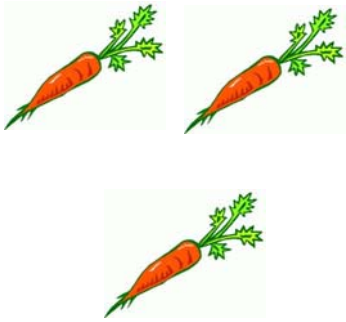

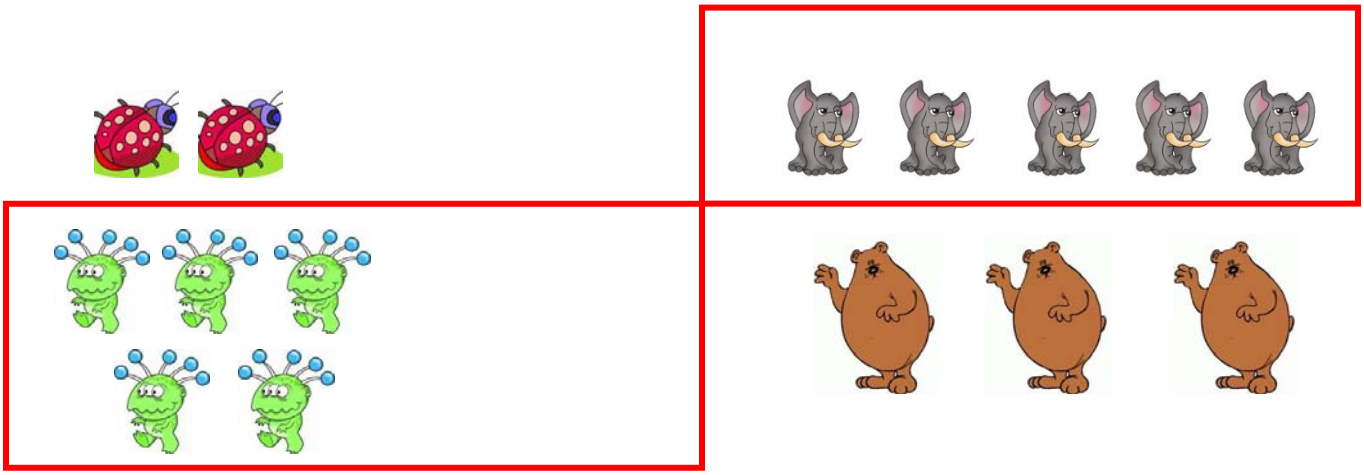

Explanation#3

Both Group 2 and group 3 have exactly 5 objects. Draw a box around both of them.

Tons of Free Math Worksheets at: © www.mathworksheetsland.com