Name: _____ Date _____

Which One Could Make This Shape? Worksheet

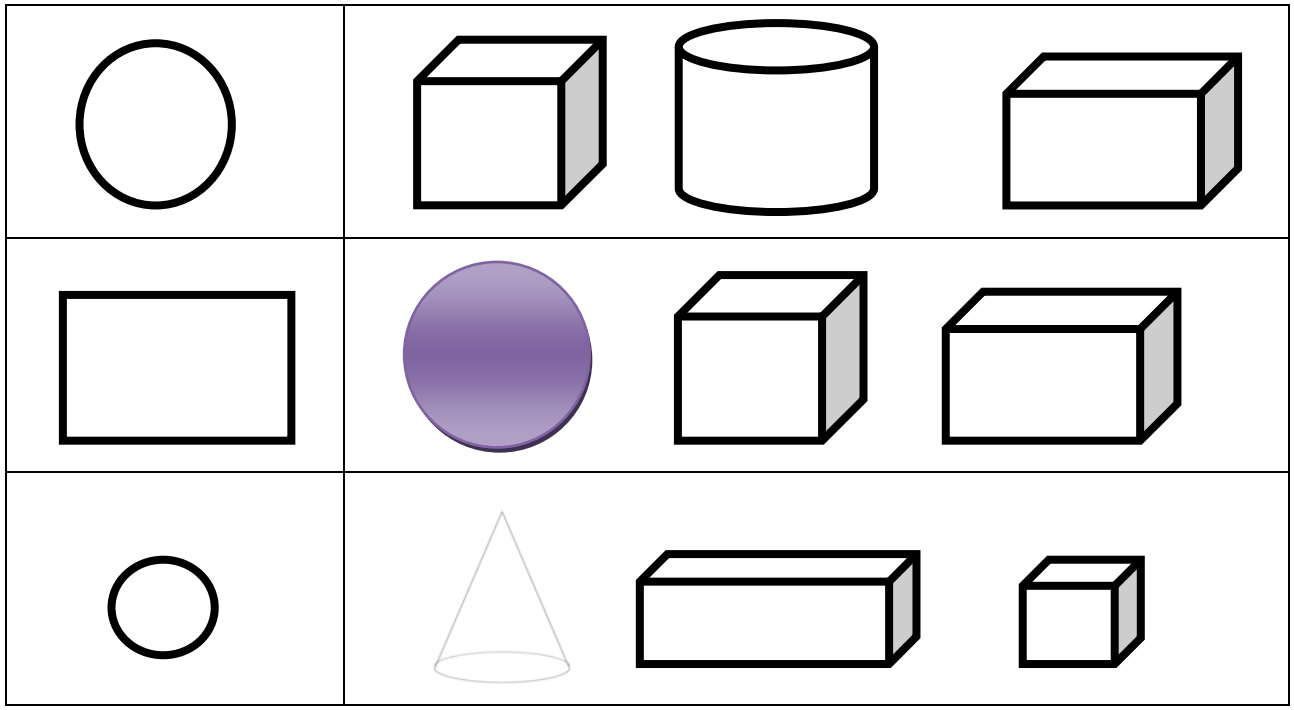

Circle the shape that you could trace a piece of to make the shape in the first row.

Shapes that only have a length and a width are called 2 dimensional.
Shapes that have a length, width, and depth are called 3 dimensional.

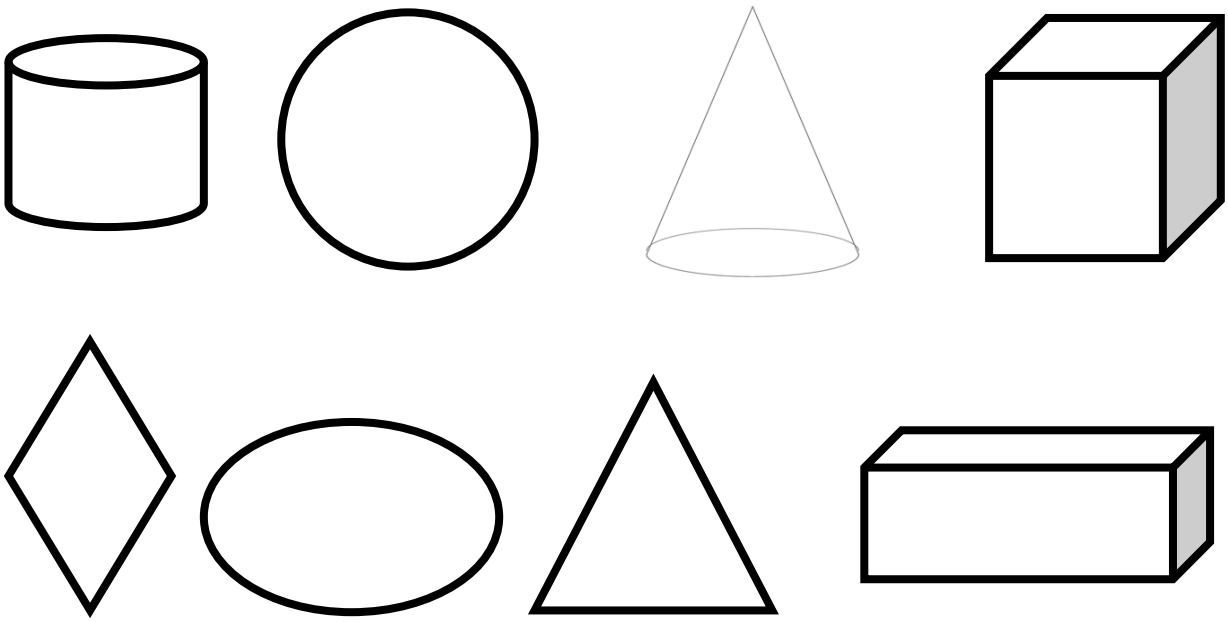

Label the 2 dimensional shapes "2-D". Label the 3 dimensional shapes "3-D".

Tons of Free Math Worksheets at: © www.mathworksheetsland.com