Name: _____ Date _____

Topic: *Estimate the Number of Objects - Worksheet 1*

Directions: Guess how many objects there are and then check by counting.

1.

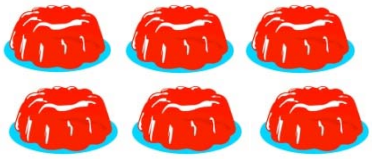

2.

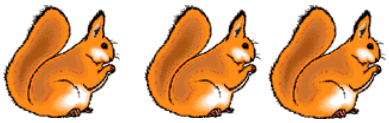

3.

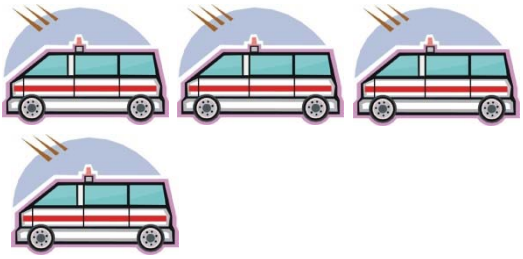

4.

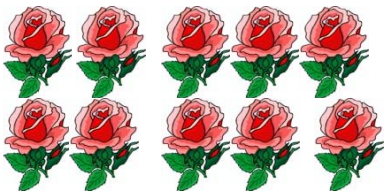

5

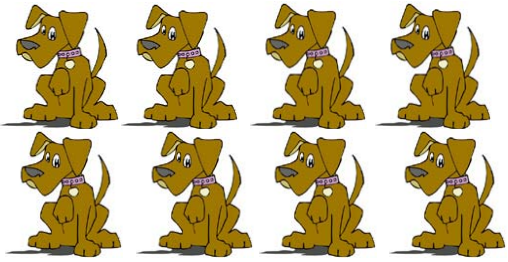

6.

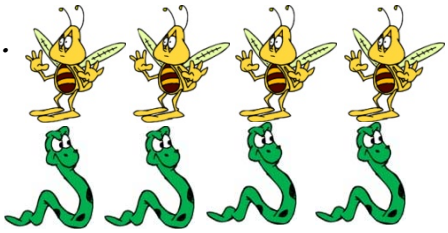

7.

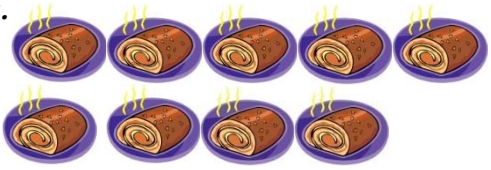

8.

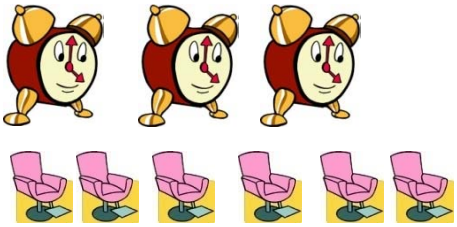

9.

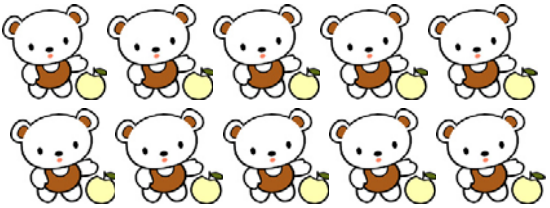

10.

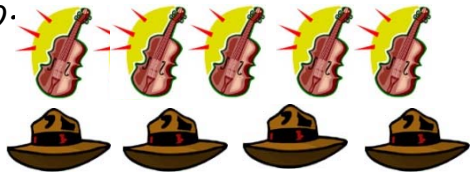

Tons of Free Math Worksheets at: © www.mathworksheetsland.com

Name: _____ Date _____

Topic: *Estimate the Number of Objects - Worksheet 2*

Directions: Guess how many objects there are and then check by counting.

1

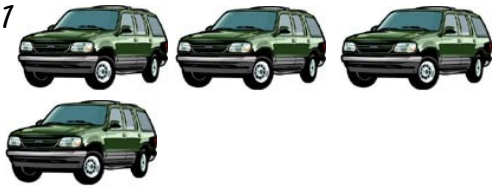

2.

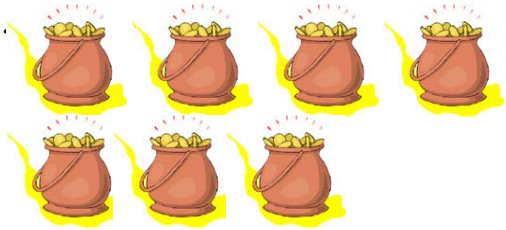

3.

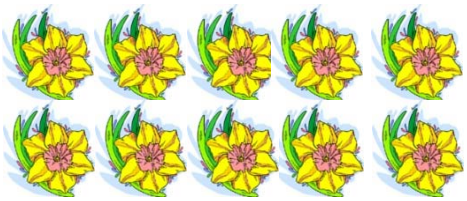

4.

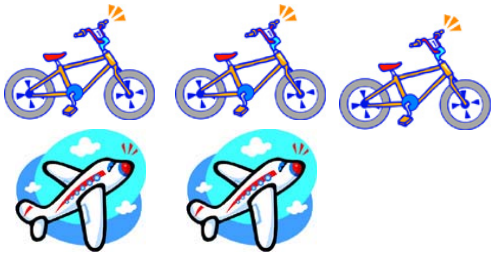

5.

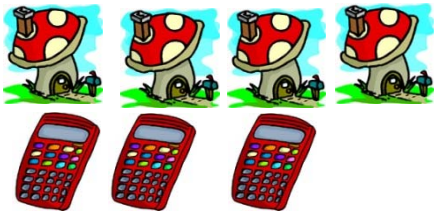

6.

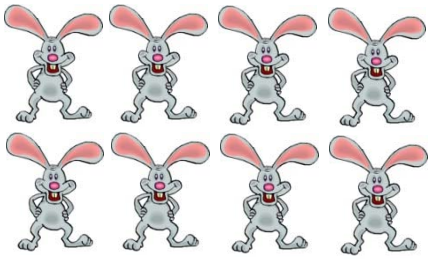

7.

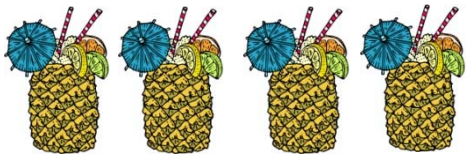

8.

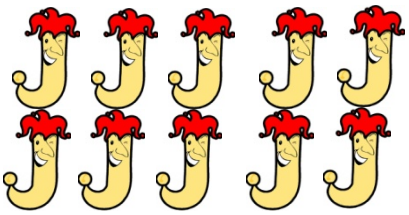

9.

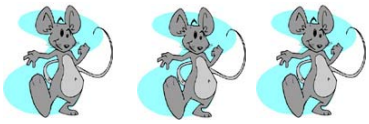

10.

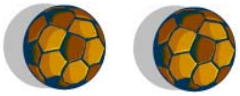

Tons of Free Math Worksheets at: © www.mathworksheetsland.com

Name: _____ Date _____

Topic: *Estimate the Number of Objects - Worksheet 3*

Directions: Guess how many objects there are and then check by counting.

1. 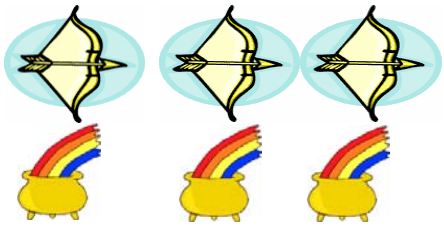

2. 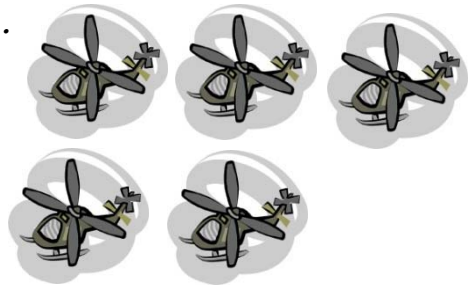

3. 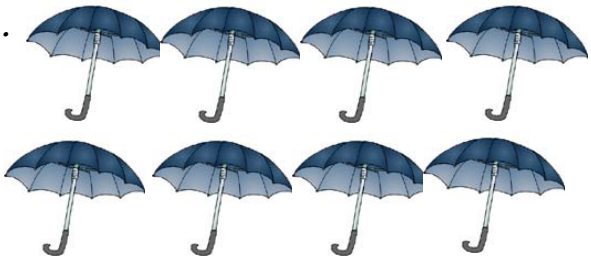

4. 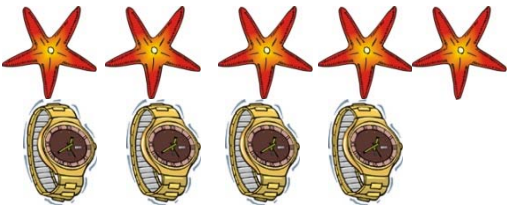

5. 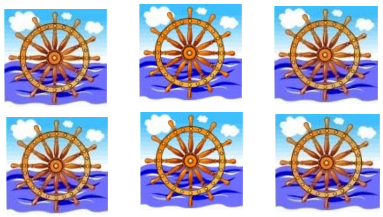

6. 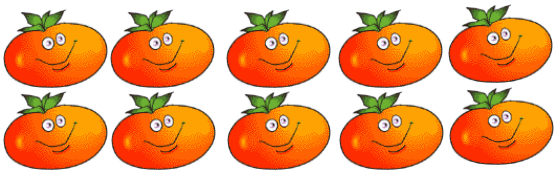

7. 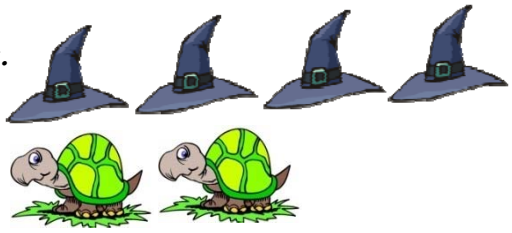

8. 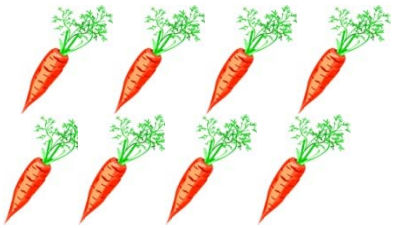

9. 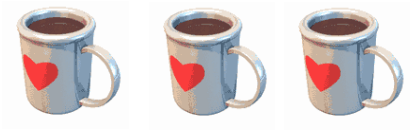

10. 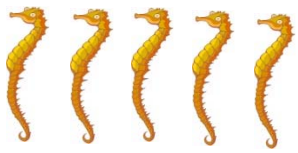

Name: _____ Date _____

Topic: *Estimate the Number of Objects - Worksheet 4*

Directions: Guess how many objects there are and then check by counting.

1. 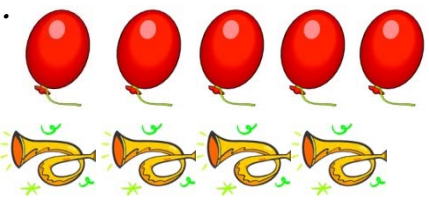

2. 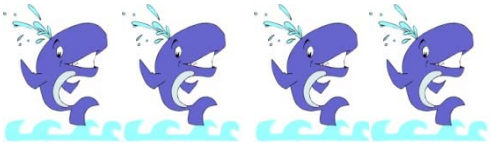

3. 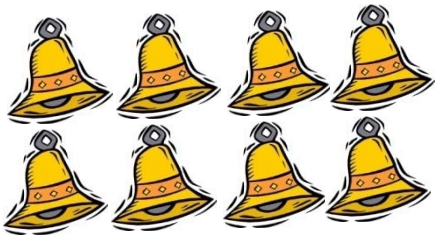

4 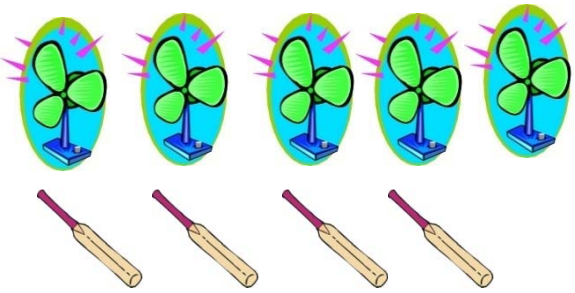

5. 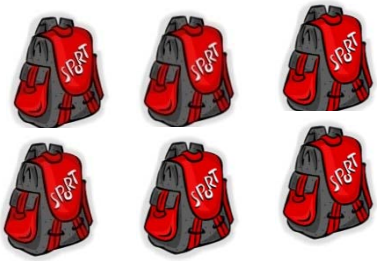

6. 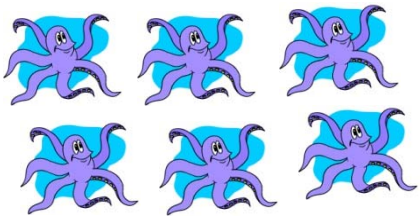

7. 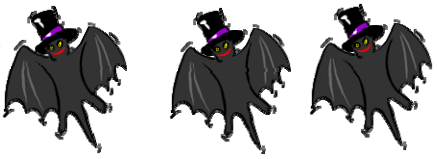

8. 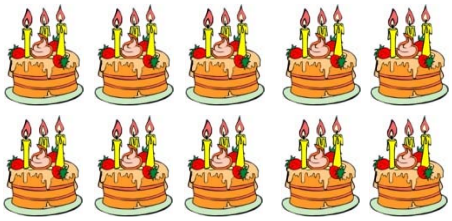

9. 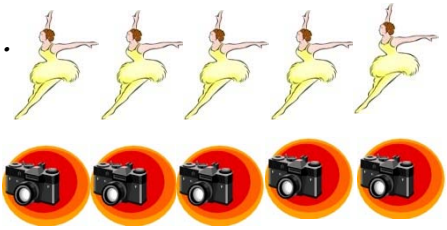

10. 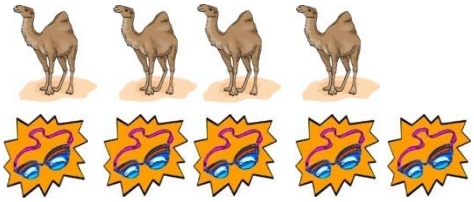

Tons of Free Math Worksheets at: © www.mathworksheetsland.com

Name: _____ Date _____

Topic: *Estimate the Number of Objects - Worksheet 5*

Directions: Guess how many objects there are and then check by counting.

1. 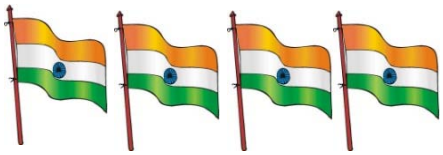

2. 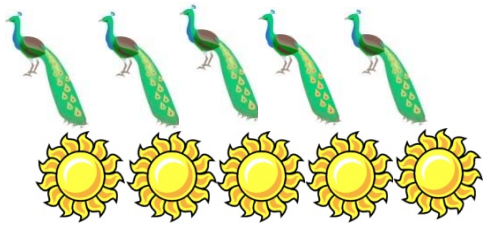

3. 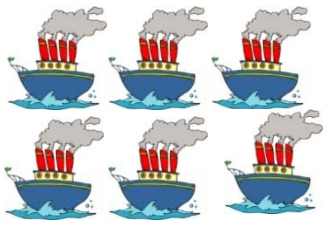

4. 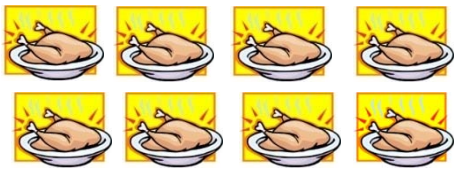

5. 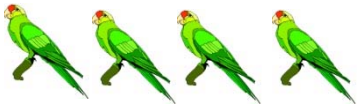

6. 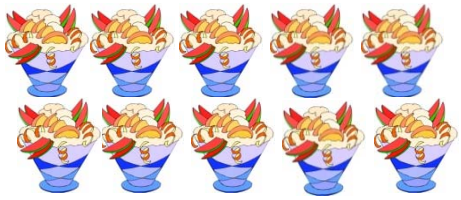

7. 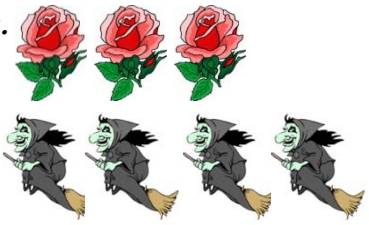

8. 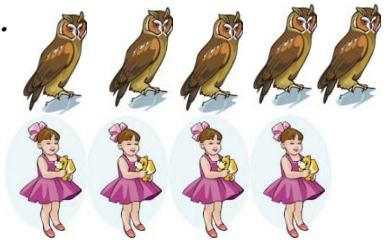

9. 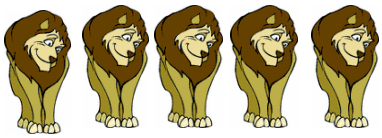

10. 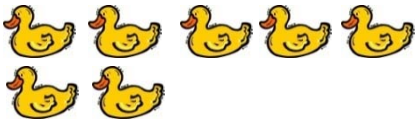