Name: _____ Date _____

Explaining More or Less Worksheet

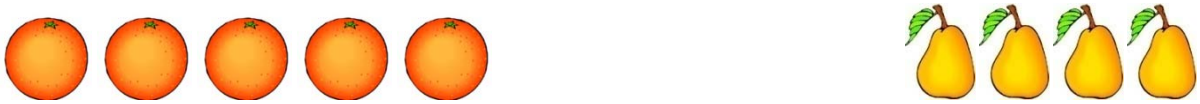

D raw a red box around the group, which has more objects in it.

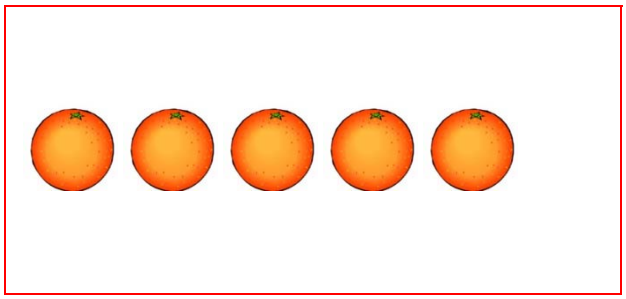

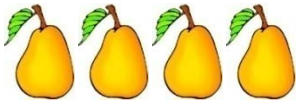

The first group has 5 oranges. The second group has 4 pears. There are more oranges than pears. You should draw a red box around the oranges.

Tons of Free Math Worksheets at: © www.mathworksheetsland.com

Name: _____ Date _____

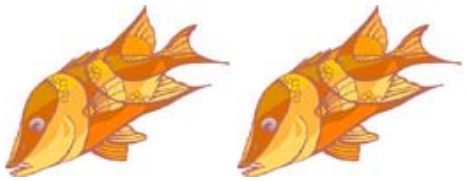

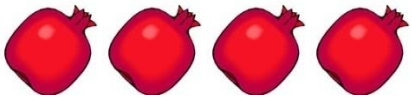

Underline the group that has more objects in it.

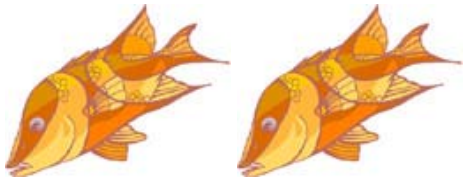

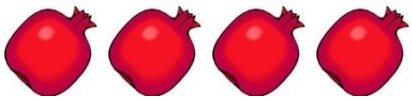

The first group has 2 fish. The second group has 4 pomegranates. There are more pomegranates. You should underline all the pomegranates.

Practice Problems

1

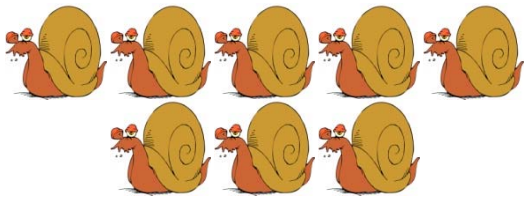

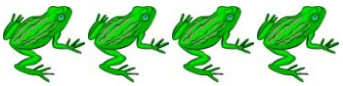

2

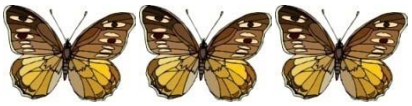

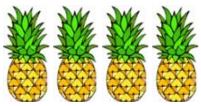