Name: _____ Date _____

Counting Numbers in a Group Worksheet – Athletic Theme

Circle the number that tells the number of people in the group.

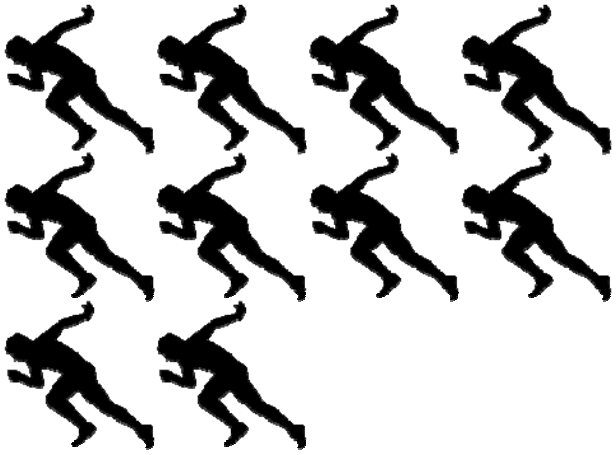

4 6 8 10 12

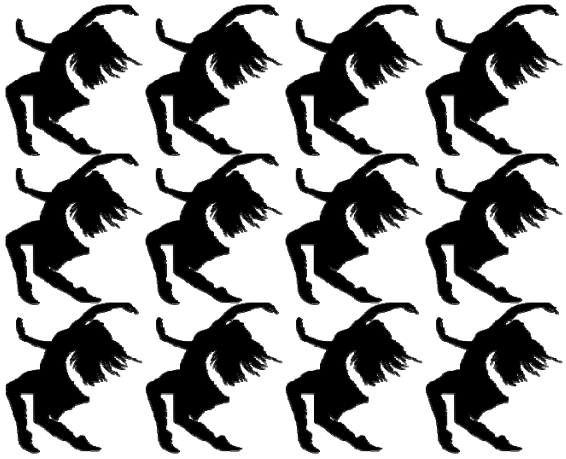

5 9 11 12 15

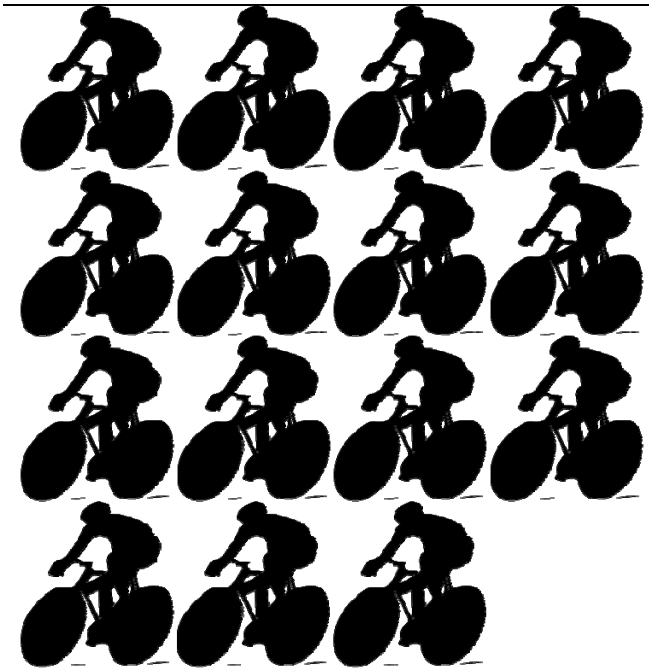

8 10 12 13 15

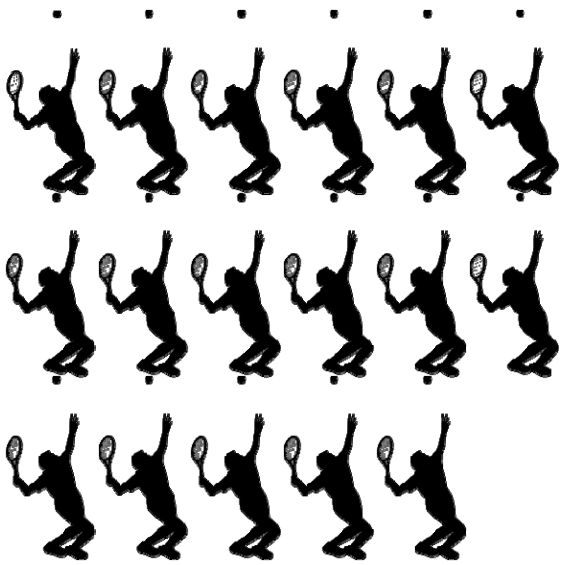

10 12 14 17 19

Tons of Free Math Worksheets at: © www.mathworksheetsland.com