Name: _____ Date _____

Topic : Number Sequencing: Worksheet 1

A. Determine which number is missing from the shape and fill in the missing number(s).

1	31	___	___	34	___	___
2	5	___	___	8	___	___
3	78	___	___	81	___	___
4	90	___	___	93	___	___
5	45	___	___	48	___	___
6	58	___	___	61	___	___
7	15	___	___	18	___	___
8	37	___	___	40	___	___
9	50	___	___	53	___	___
10	15	___	___	18	___	___

Tons of Free Math Worksheets at: © www.mathworksheetsland.com

Name: _____ Date _____

Topic : Number Sequencing: Worksheet 2

A. Determine which number is missing from the shape and fill in the missing number(s).

1	35	___	___	38	___	___
2	9	___	___	12	___	___
3	11	___	___	14	___	___
4	52	___	___	55	___	___
5	66	___	___	69	___	___
6	72	___	___	75	___	___
7	18	___	___	21	___	___
8	24	___	___	27	___	___
9	28	___	___	31	___	___
10	34	___	___	38	___	___

Tons of Free Math Worksheets at: © www.mathworksheetsland.com

Name: _____ Date _____

Topic : Number Sequencing: Worksheet 3

A. Determine which number is missing from the shape and fill in the missing number(s).

1	42	___	___	45	___	___
2	7	___	___	10	___	___
3	15	___	___	18	___	___
4	71	___	___	74	___	___
5	45	___	___	48	___	___
6	25	___	___	28	___	___
7	30	___	___	33	___	___
8	26	___	___	29	___	___
9	90	___	___	93	___	___
10	69	___	___	72	___	___

Tons of Free Math Worksheets at: © www.mathworksheetsland.com

Name: _____ Date _____

Topic : Number Sequencing: Worksheet 4

A. Determine which number is missing from the shape and fill in the missing number(s).

1	2	___	___	5	___	___
2	24	___	___	27	___	___
3	26	___	___	29	___	___
4	31	___	___	34	___	___
5	81	___	___	84	___	___
6	21	___	___	24	___	___
7	26	___	___	29	___	___
8	39	___	___	42	___	___
9	28	___	___	31	___	___
10	17	___	___	20	___	___

Tons of Free Math Worksheets at: © www.mathworksheetsland.com

Name: _____ Date _____

Topic : Number Sequencing: Worksheet 5

A. Determine which number is missing from the shape and fill in the missing number(s).

1	8	___	___	11	___	___
2	37	___	___	40	___	___
3	28	___	___	31	___	___
4	11	___	___	14	___	___
5	19	___	___	22	___	___
6	72	___	___	75	___	___
7	23	___	___	26	___	___
8	38	___	___	41	___	___
9	4	___	___	7	___	___
10	1	___	___	4	___	___

Tons of Free Math Worksheets at: © www.mathworksheetsland.com