Name: _____ Date _____

Count Forward from a Given Number with Pictures

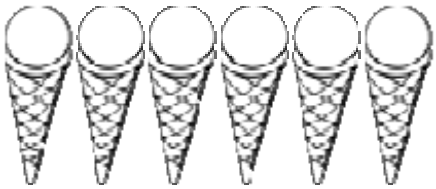

1) Count the number of ice cream cones above. Which set below has one more?

A) 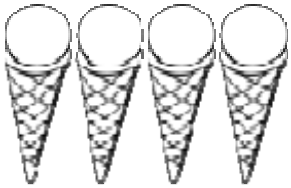

B) 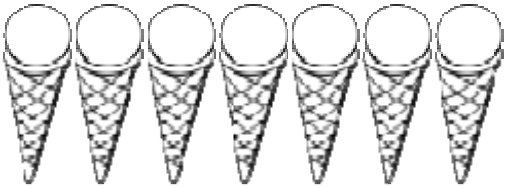

C) 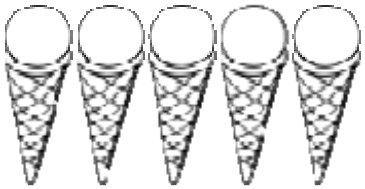

D) 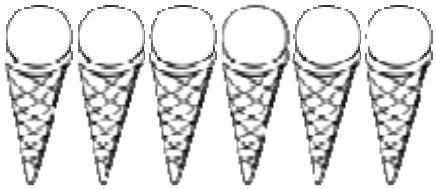

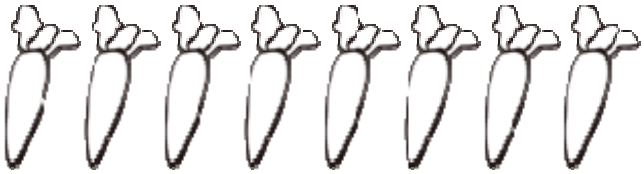

2) How many carrots are above? _____

Circle the set of carrots below that has one more carrot than above.

A) 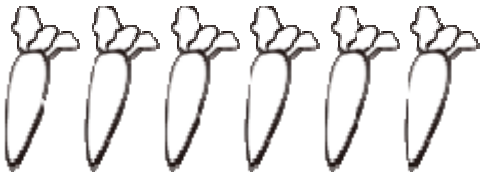

B) 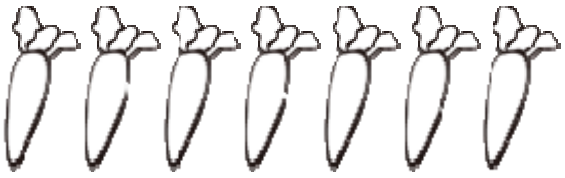

C) 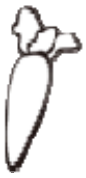

D) 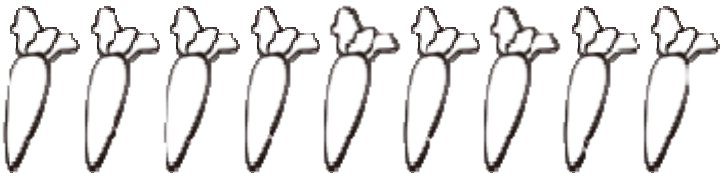

Tons of Free Math Worksheets at: © www.mathworksheetsland.com