Name: _____ Date _____

Addition and Subtraction Word Problems Guided Lesson Explanation

#1.

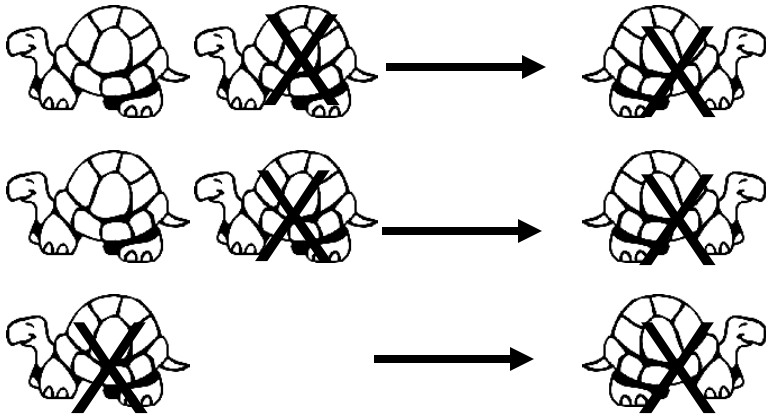

An easy way to do this is to cross out the turtle that left completely.

That leaves us with 2 turtles still eating away at the grass.

#2 We just need to count the dots and make sure the counts match:

4 + 2 = 6

A) ▢▢▢▢▢ + ▢▢▢ = ▢▢▢▢▢▢▢▢

5 3 8

B) ▢▢▢▢ + ▢▢ = ▢▢▢▢▢▢

4 **2** **6**

C) ▢▢▢▢▢▢▢ + ▢▢▢▢ = ▢▢▢▢▢▢▢▢▢▢▢

7 4 11

D) ▢▢▢▢ + ▢▢▢▢ = ▢▢▢▢▢▢▢▢

4 4 8

As we can see, letter b follows the same exact addition sentence.

Tons of Free Math Worksheets at: © www.mathworksheetsland.com

Name: _____ Date _____

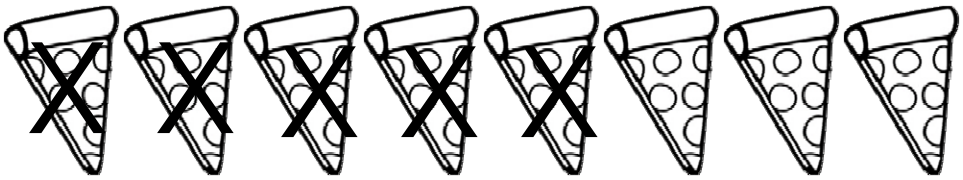

#3

Jeremy has the 8 slices displayed below. If we cross out 5 slices, that will show us the remaining number of slices.

This leaves us with 3 slices of pizza. 1 2 3

This can also be written as:

8 - 5 = 3

Tons of Free Math Worksheets at: © www.mathworksheetsland.com