Name _____ Date _____

The Measure of Center of Data Sets - Matching Worksheet

Match the word problems to their answers.

_____ 1. The dot plot shows the number of bags per person. What is the mean and median of the data set?

a. 6

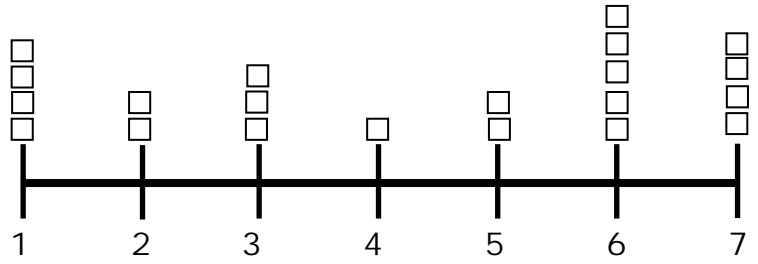

_____ 2. The dot plot shows the number of fridges sold over the last 5 days.

b. 15

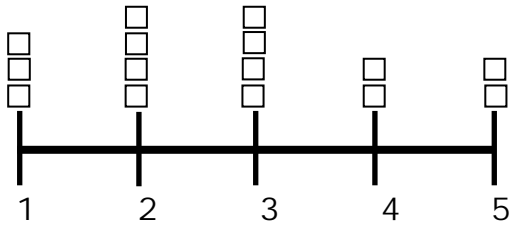

What is the total number of fridges sold?

_____ 3. The dot plot shows the number of books Alan purchased over the last 7 days.

c. 3, 4

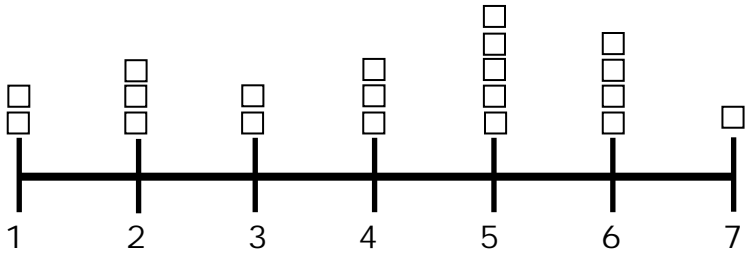

What is the range of the data?

Tons of Free Math Worksheets at: © www.mathworksheetsland.com