Name _____ Date _____

Finding the Area of Odd Shapes - Guided Lesson

Complete the following problems:

1)

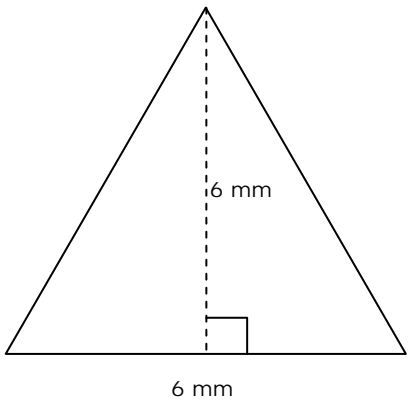

What is the area of this triangle?

2)

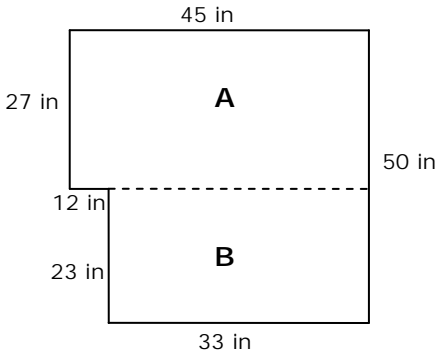

What is the area of this figure?

3)

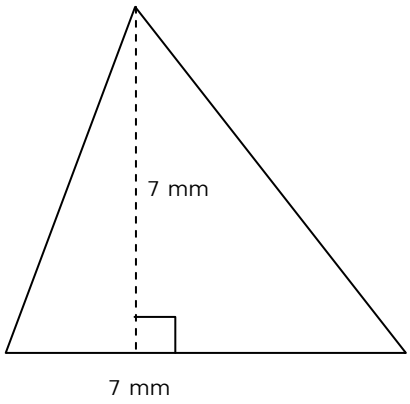

What is the area of this triangle?

Tons of Free Math Worksheets at: © www.mathworksheetsland.com