Name _____ Date _____

Recognize Right Triangles as Category - Matching Worksheet

Match the word problems to their answers.

_____ 1.

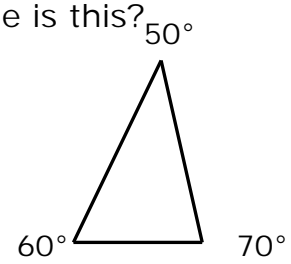

What kind of triangle is this?

_____ 2.

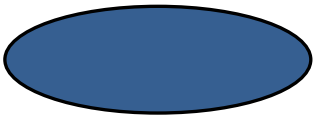

What figure is this?

_____ 3.

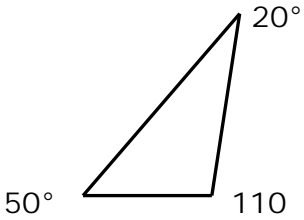

What kind of triangle is this?

_____ 4.

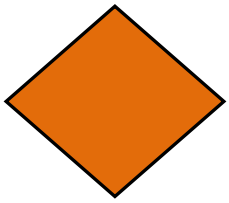

What figure is this?

_____ 5.

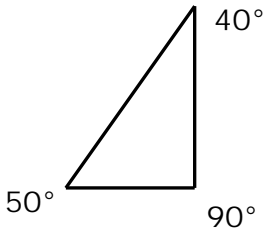

What kind of triangle is this?

a. Obtuse

b. Rhombus

c. Acute

d. Right

e. Oval

Tons of Free Math Worksheets at: © www.mathworksheetsland.com