Name _____ Date _____

Recognize and Draw Shapes Independent Practice Worksheet

Complete all the problems. Make sure to draw pictures to help you solve the problems.

1.

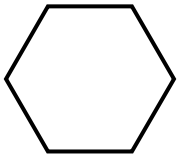

What is the name of this type of figure?

2.

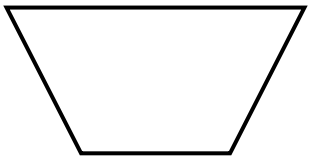

How many sides does this figure have?

3.

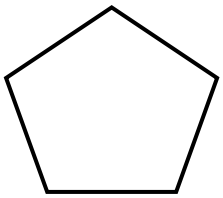

What is the name of this type of figure?

4.

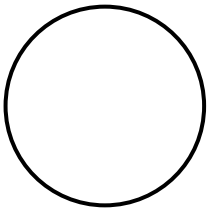

How many sides does this figure have?

5.

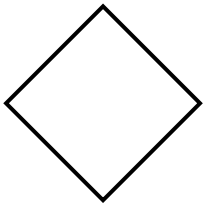

What is the name of this type of figure?

Tons of Free Math Worksheets at: © www.mathworksheetsland.com

Name _____ Date _____

6.

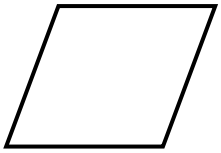

What is the name of this type of figure?

7.

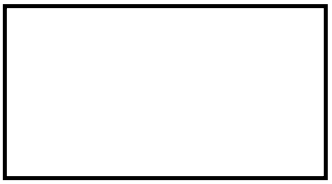

How many sides does this figure have?

8.

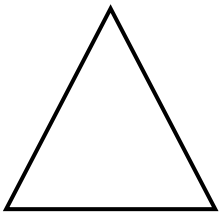

What is the name of this type of figure?

9.

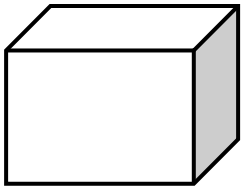

How many sides does this figure have?

10.

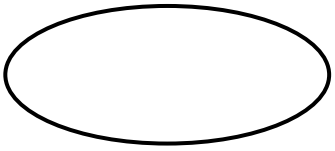

What is the name of this type of figure?

Tons of Free Math Worksheets at: © www.mathworksheetsland.com