Name _____ Date _____

Measure the length Word Problems - Matching Worksheet

Match the picture with their units of boxes measurements.

_____ 1.

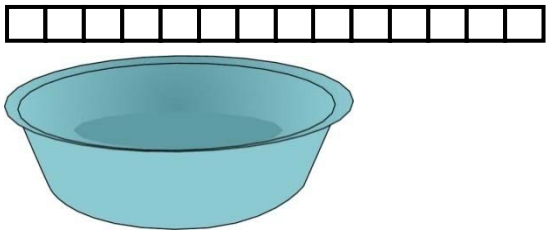

a. 8

_____ 2.

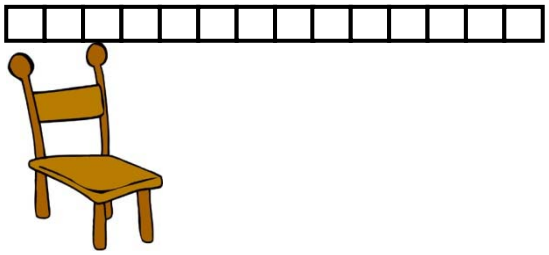

b. 13

_____ 3.

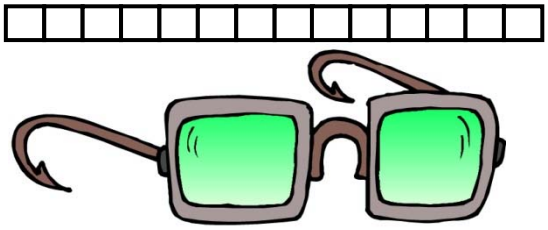

c. 9

_____ 4.

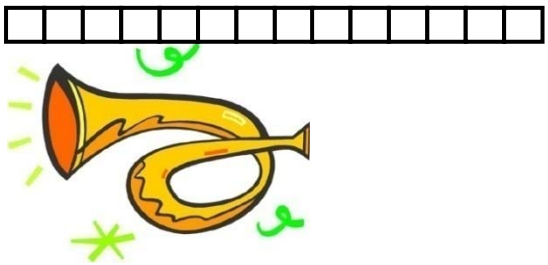

d. 7

_____ 5.

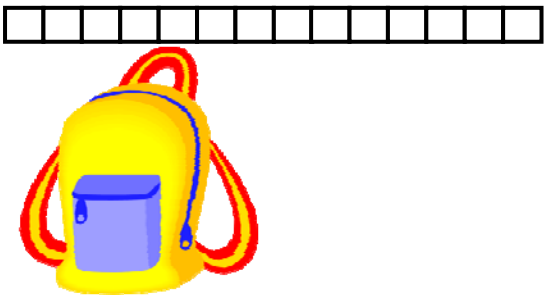

e. 4

Tons of Free Math Worksheets at: © www.mathworksheetsland.com