Name _____ Date _____

Organizing and Understanding Data - Guided Lesson Explanations

Explanation to #1

Step 1) Count all teachers of each subject.

English teachers

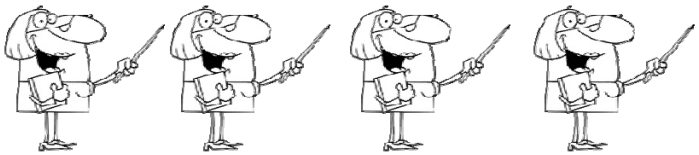

1 2 3 4 **= 4**

History teachers

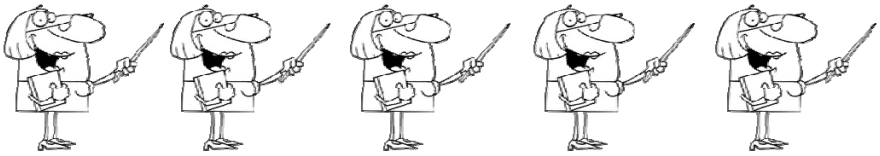

1 2 3 4 5 **= 5**

Geography teachers

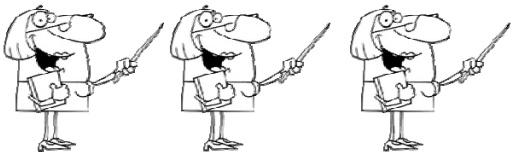

1 2 3 **= 3**

Step 2) now we can easily answer the three questions.

A) After counting, there are 3 geography teachers.
B) There are 5 history teachers which is the biggest number of teachers.
C) 3 is the smallest number and that is for the geography teachers.

Tons of Free Math Worksheets at: © www.mathworksheetsland.com

Name _____ Date _____

Explanation to #2

Step 1) Start counting all tools one by one.

Hammer

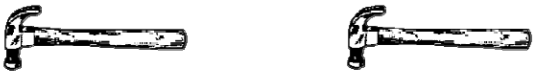

= 2

1 2

Screw driver

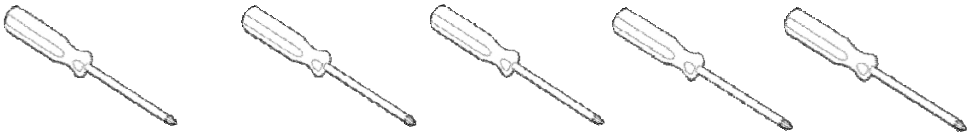

= 5

1 2 3 4 5

Drill

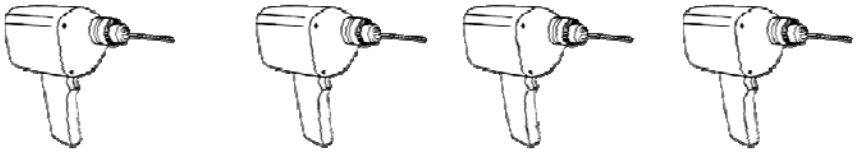

= 4

1 2 3 4

Step 2) now we can easily answer three questions.

A) After counting, we find that there are 4 drills in the store.
B) There are 5 screw drivers which is the biggest number of tools.

C) After counting, add all the tools (Hammer + Screw driver + Drill)

(2 + 5 + 4) = 11

Tons of Free Math Worksheets at: © www.mathworksheetsland.com

Name _____ Date _____

Explanation to #3

Step 1) Count all the vehicles.

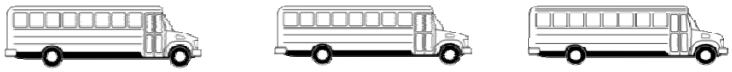

Buses

1 2 3 = 3

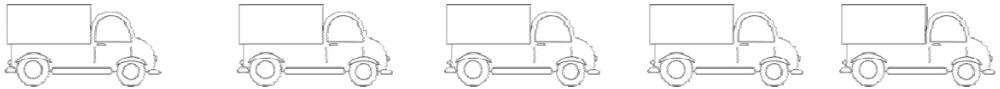

Trucks

1 2 3 4 5 = 5

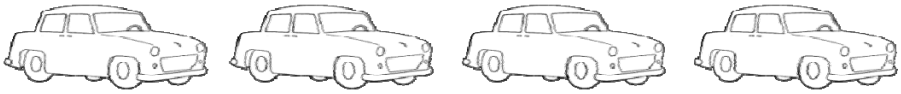

Cars

1 2 3 4 = 4

Step 2) we will solve each question with the help of step 1.

A) After counting, we found that there are 4 cars.

B) After counting, we add all automobiles (Car + Truck + Bus)

(4 + 5 + 3) = 12

C) After counting, it is concluded that the truck is most frequent vehicle.

Tons of Free Math Worksheets at: © www.mathworksheetsland.com